MINHA ATIVIDADE

NOME: _____

DATA: ____/____/_____

Tudo Sala de Aula

1.

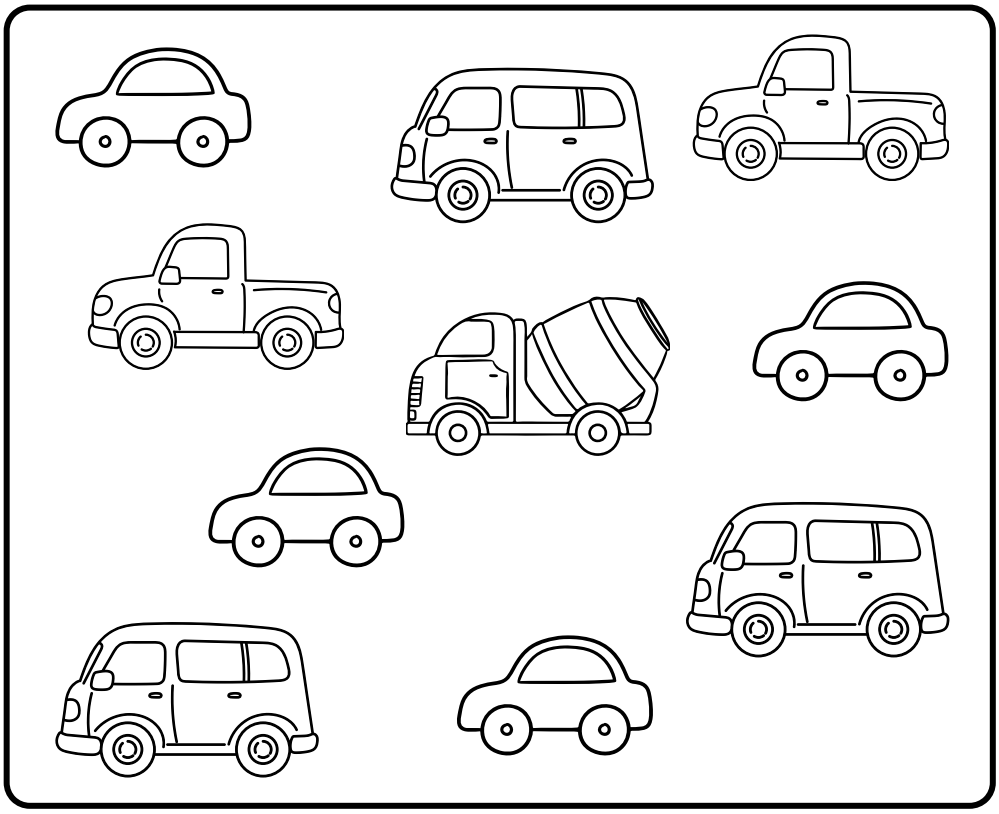

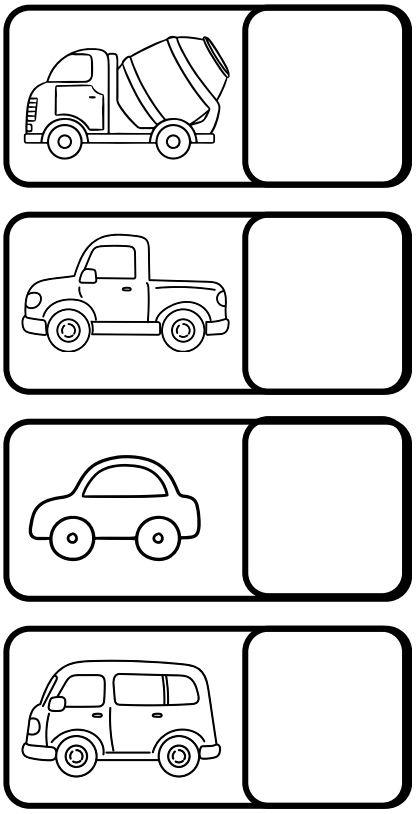

CONTE OS ELEMENTOS E REGISTRE A QUANTIDADE.

2.

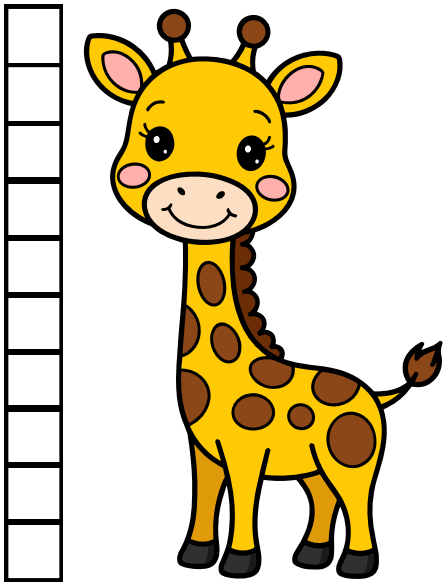

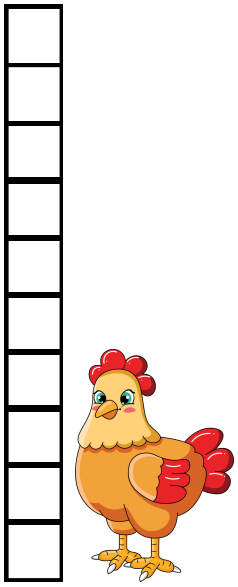

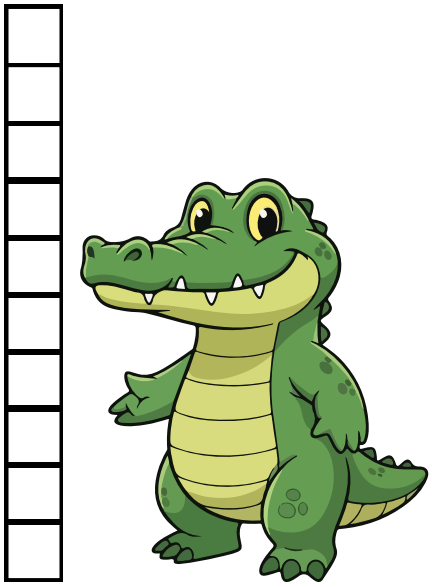

PINTE OS QUADRINHOS QUE REPRESENTAM A ALTURA DOS ANIMAIS E REGISTRE.

GIRAFA = _____

GALINHA = _____

JACARÉ = _____