MINHA ATIVIDADE

NOME: _____

DATA: ____/____/_____

Tudo Sala de Aula

1. CONTE OS ELEMENTOS E REGISTRE A QUANTIDADE.

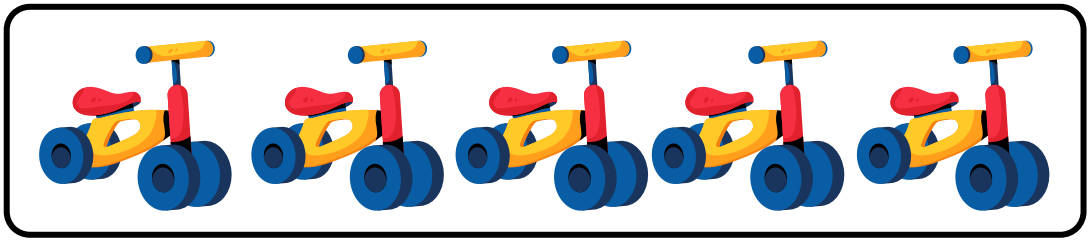

= ☐

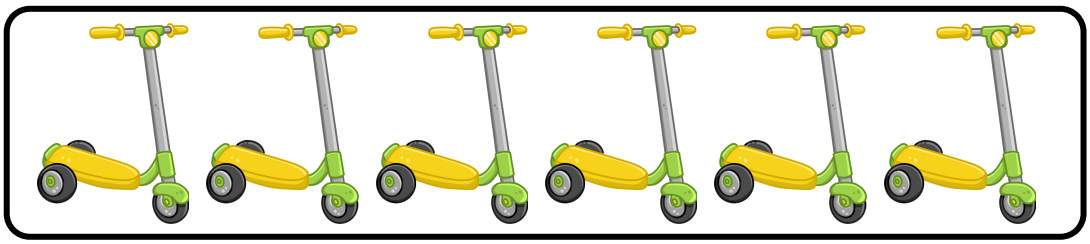

= ☐

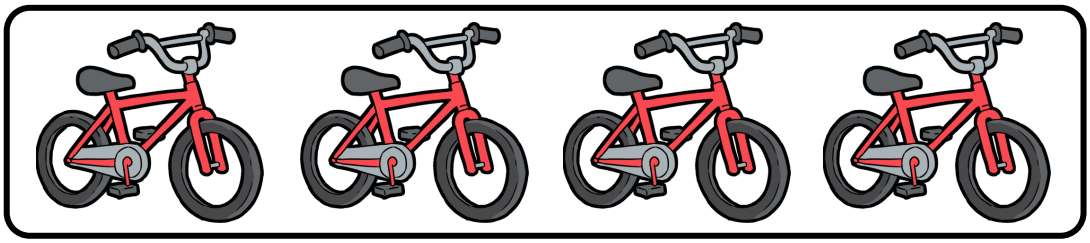

= ☐

2. CONTINUE DESENHANDO ATÉ COMPLETAR A QUANTIDADE INDICADA.

2

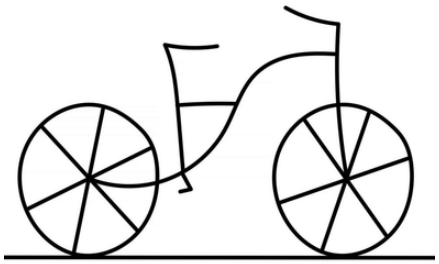

3

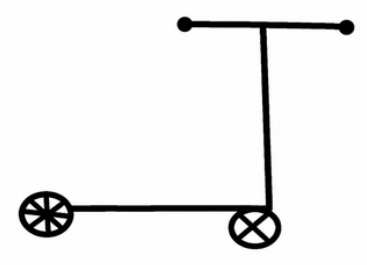